# Solve problems involving the calculation of percentages

**Place A - F in order from smallest value to largest**

| A | B | C | D | E | F |
|---|---|---|---|---|---|
| 10% of 1560 | 25% of 600 | 20% of 800 | 75% of 180 | 50% of 340 | 90% of 200 |

| | | | | | |
|---|---|---|---|---|---|
| | | | | | |

smallest → biggest

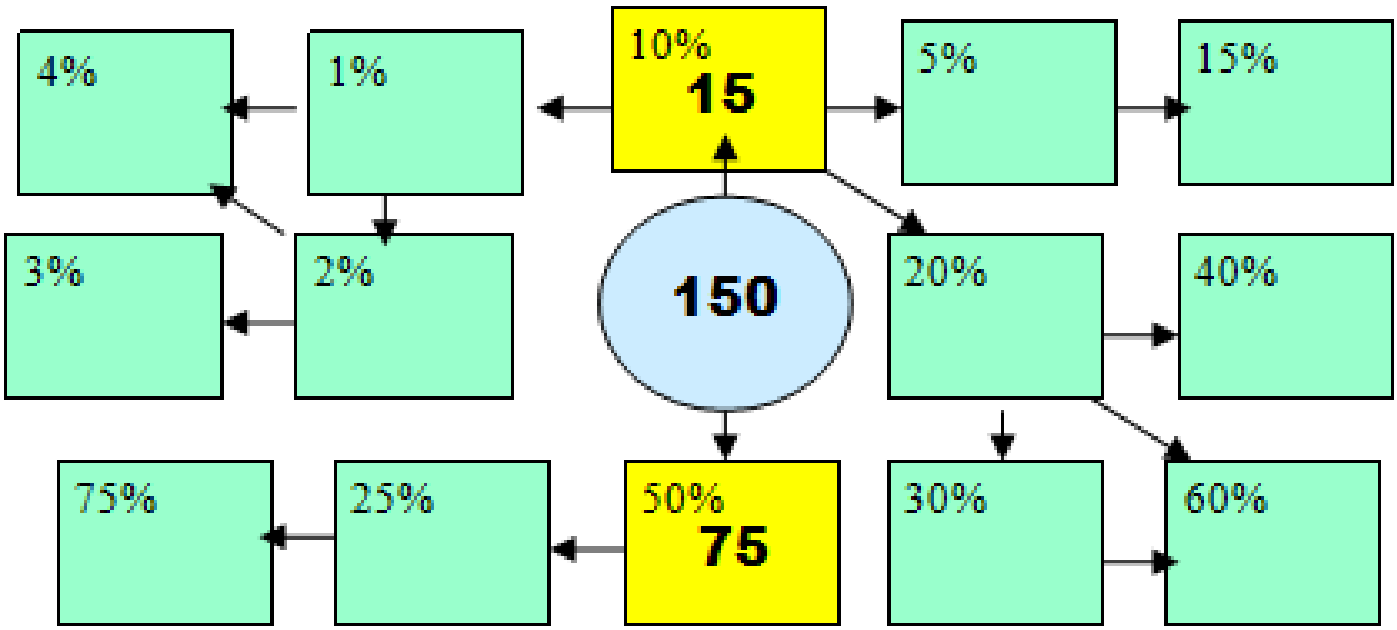

**Use 10% and 50% to help find the other percentages then answer the questions**

2a) Find 80% of 150

2b) Find 35% of 150

2c) Find 22% of 150

2d) Find 99% of 150

2e) Find 11% of 150

2f) Find 39% of 150

# Solve problems involving the calculation of percentages

Write the percentage of the shaded part of each shape

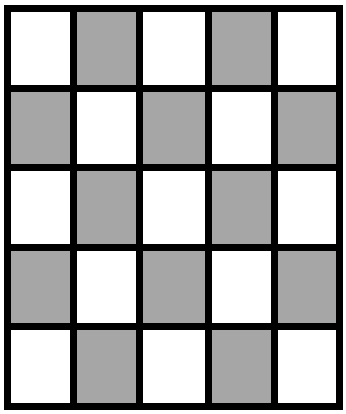

%

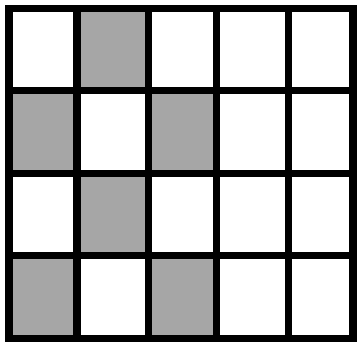

%

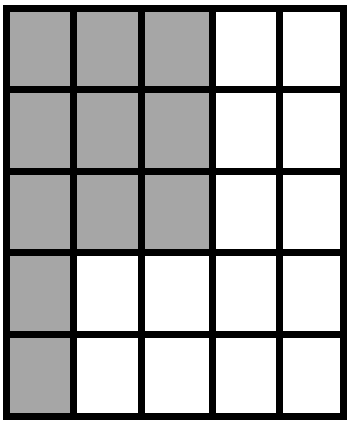

%

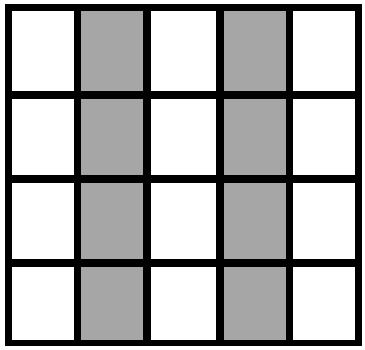

%

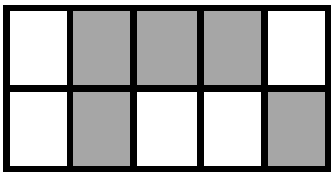

%

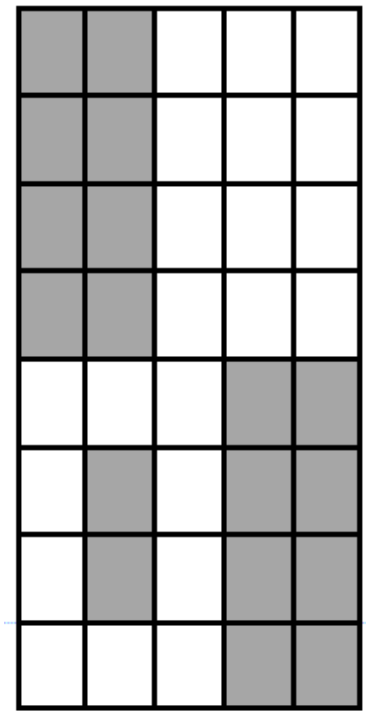

%