

Written

subtraction

methods

| 1000's | 100's | 10's | 1's |
|-----------|---------------------------------------|----------|-----|
| 1000 1000 | 100 (100) (100) (100) 100 | 10 10 10 | |

| | | _ | | | 8 | 12 | 1 |
|---|-----|-------|-----|----|------------|-------|----|
| | 8 | 7 | 4 | | <i>,</i> 9 | 3 | 2 |
| - | 5 | 2 | 3 | - | 4 | 5 | 7 |
| | 3 | 5 | 1 | | 4 | 7 | 5 |
| Α | nsw | er: 3 | 351 | Ar | rswe | er: 4 | 75 |



Year 3

Year 4

www.pocketprivatetutor.co.uk



Written subtraction

Choose a written method to calculate the following: Step 1

Choose a written method to calculate the following: Step 2

Choose a written method to calculate the following: Step 3

$$612 - 325 =$$

Solve the word problem:

Ryan is saving his pocket money to buy a trampoline. The trampoline costs £358. He has saved £186.

How much more does he need to save?

Lucinda earned 3230 points on TTRockstars. She bought a new instrument which cost her 1099 points.


How many points does she have left?




Written subtraction





Choose a written method to calculate the following: Step 1







Choose a written method to calculate the following: Step 2





Choose a written method to calculate the following: Step 3





Solve the word problem: